Quante sono le palline? Scrivi il numero esatto nella casella sottostante.

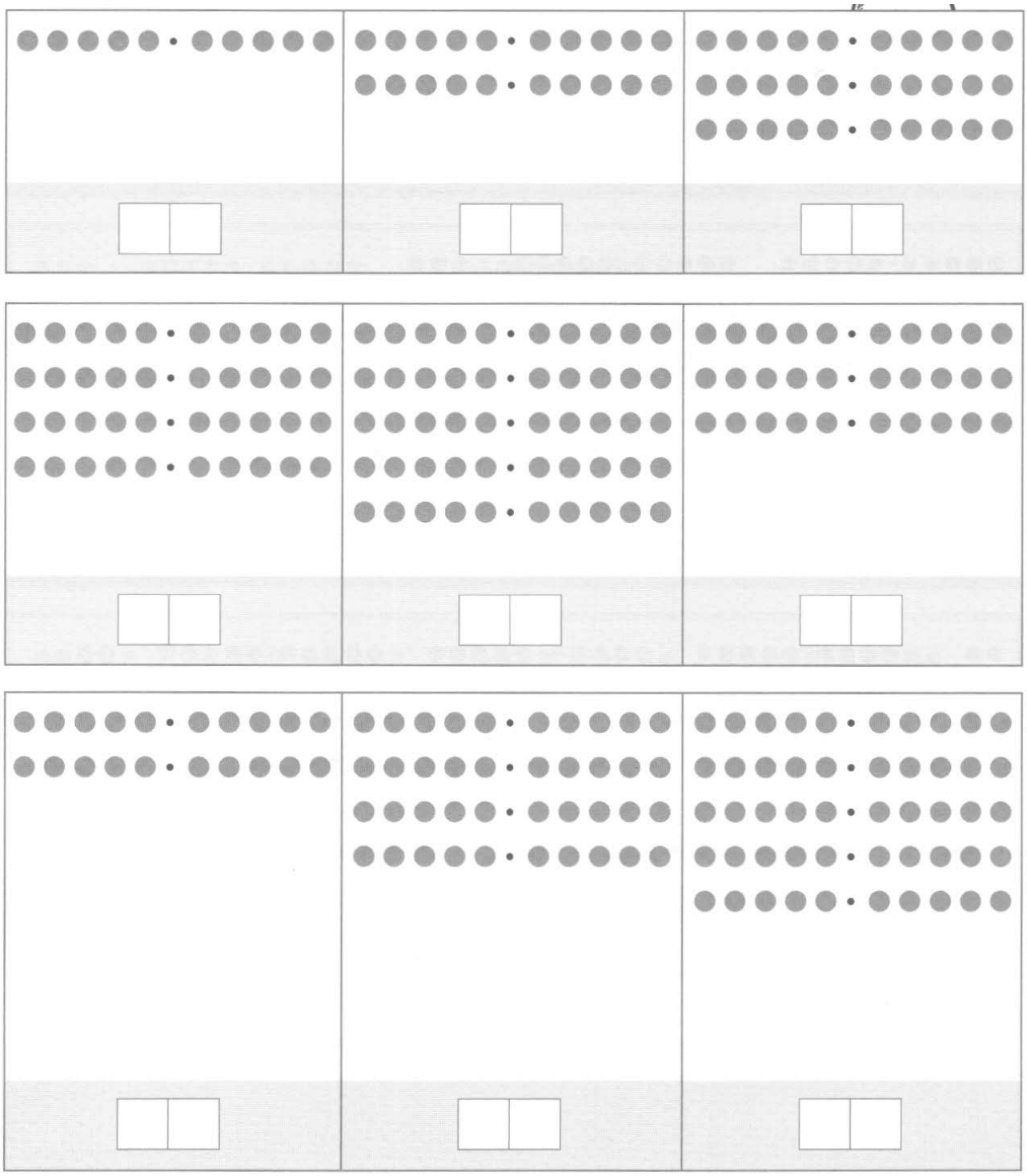

Quante sono le palline? Scrivi il numero esatto nella casella sottostante.

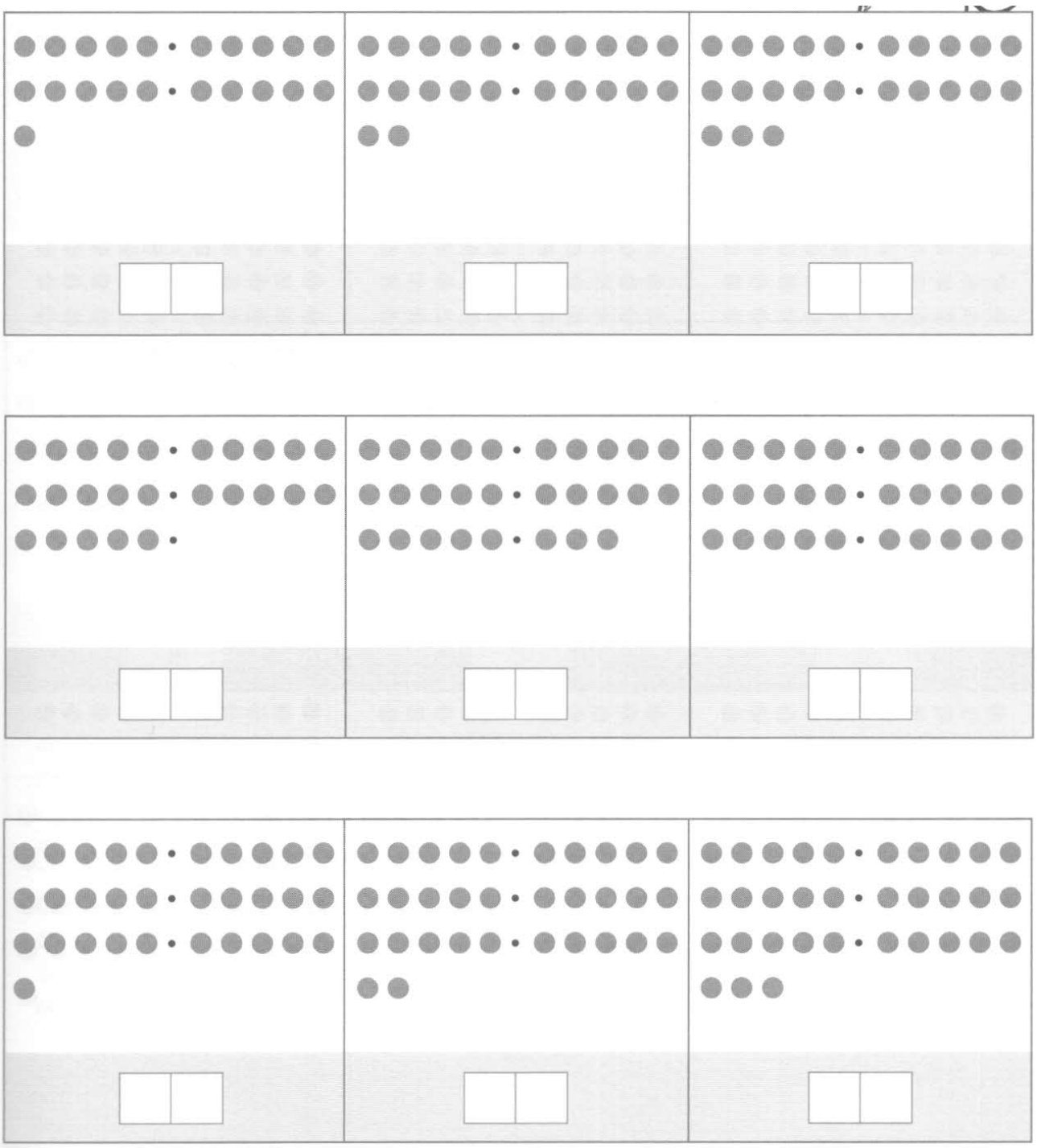

Quante sono le palline? Scrivi il numero esatto nella casella sottostante.

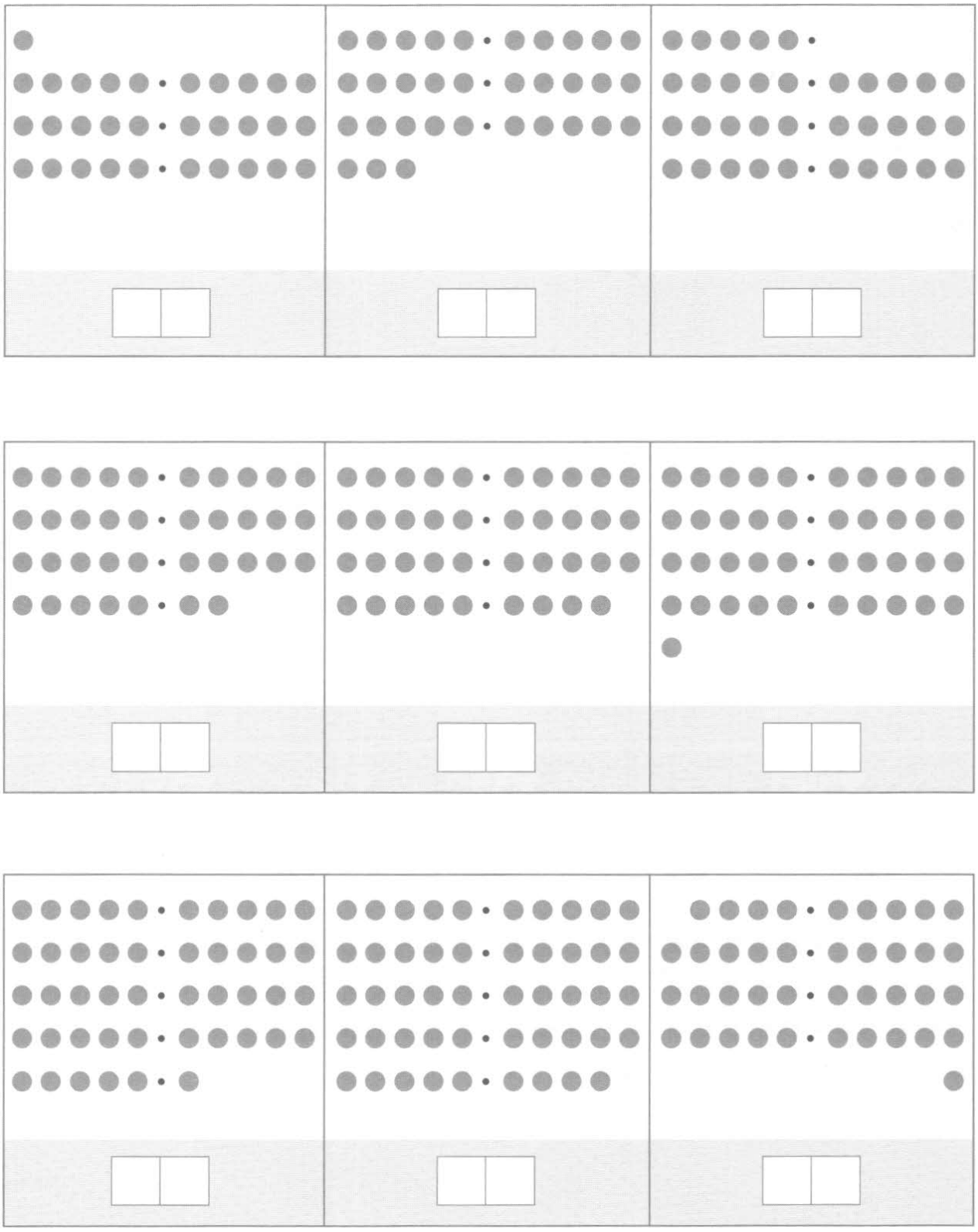